Let's Add!

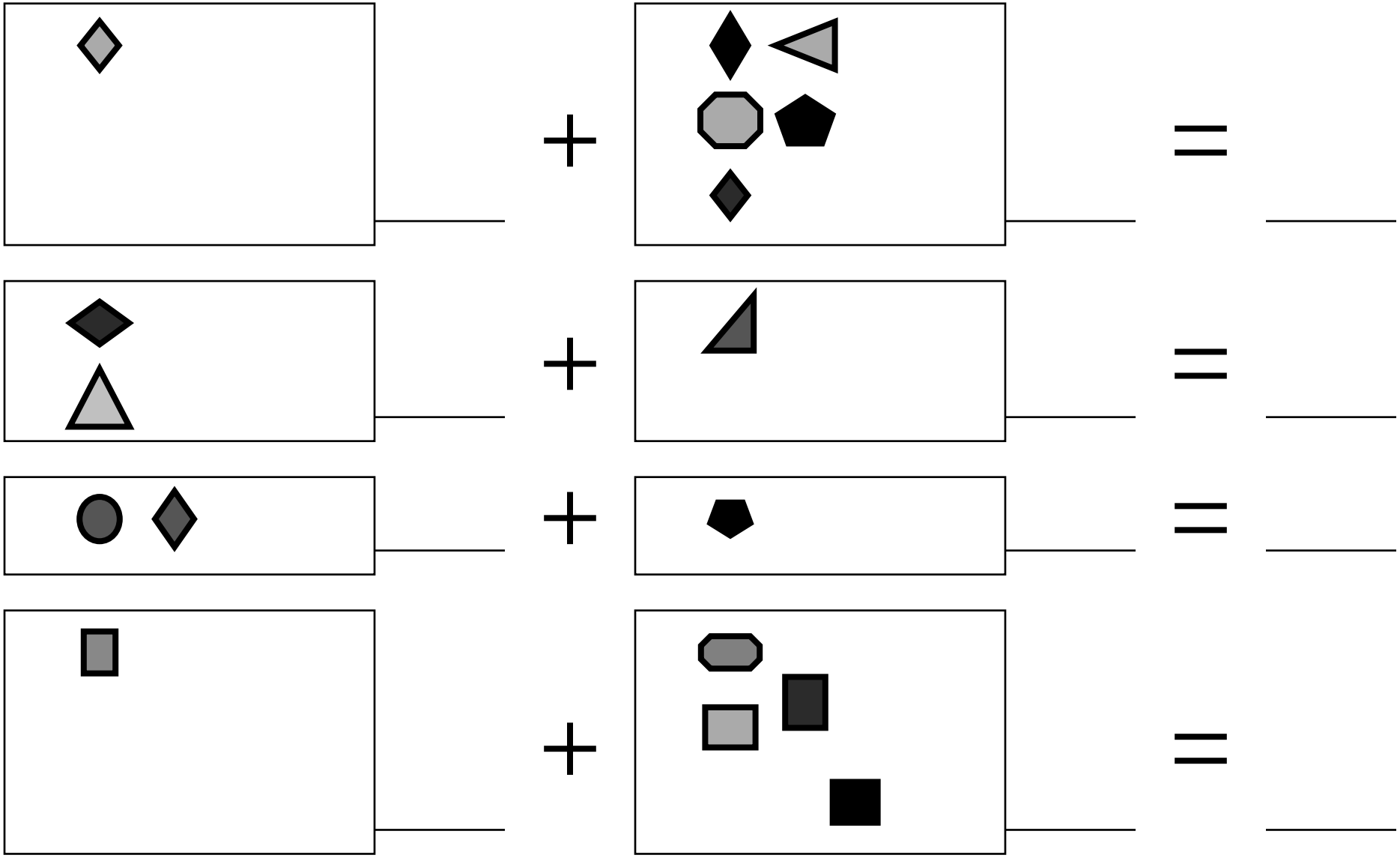

Count the number of shapes in each group, and write the total.

©2001-2006 abcteach® - All Rights Reserved

User-created with abctools™... www.abcteach.com

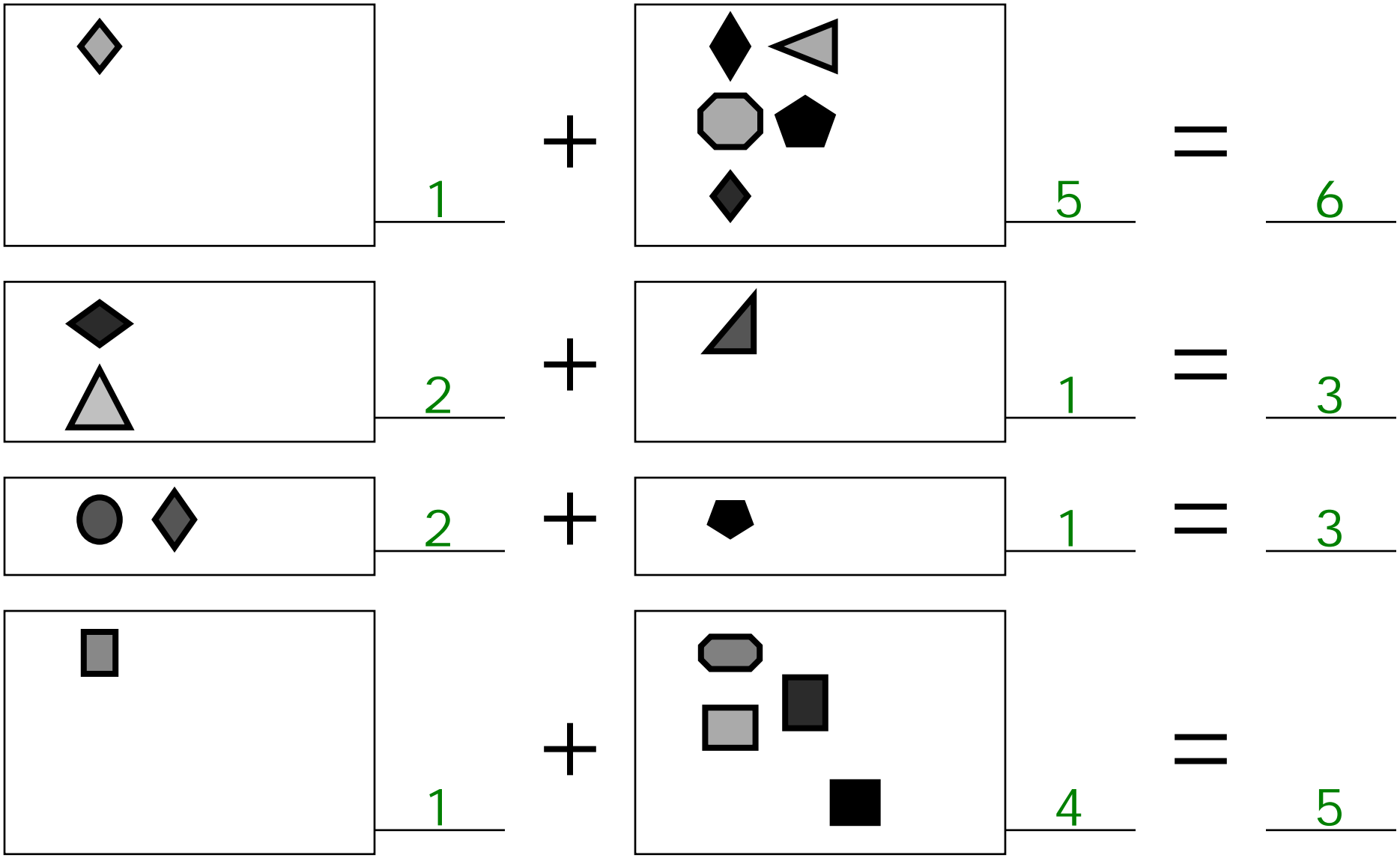

©2001-2006 abcteach® - All Rights Reserved

User-created with abctools™... www.abcteach.com