Worksheet #1

NAME:

How LONG are these LENGTHS?

1. Use a 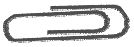 to find out how many paper clips long each object is. Write your answer.

2. Use a 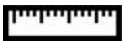 to find out how many inches long each object is. Write your answer to the nearest inch.

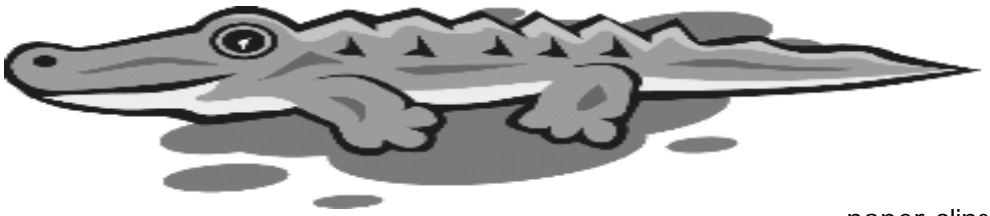

_____ paper clips long

_____ inches long

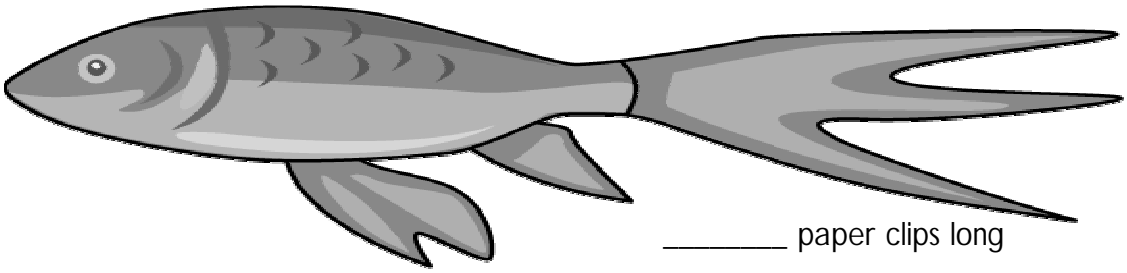

_____ paper clips long

_____ inches long

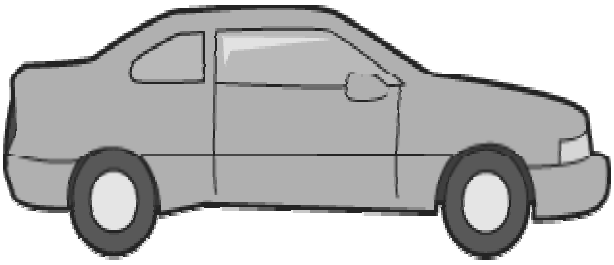

_____ paper clips long

_____ inches long

©2005abcteach.com

_____ paper clips long

_____ inches long

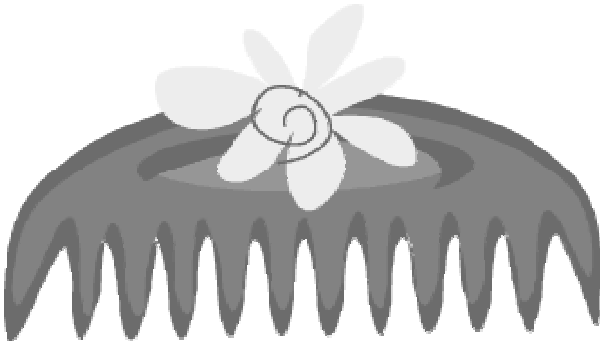

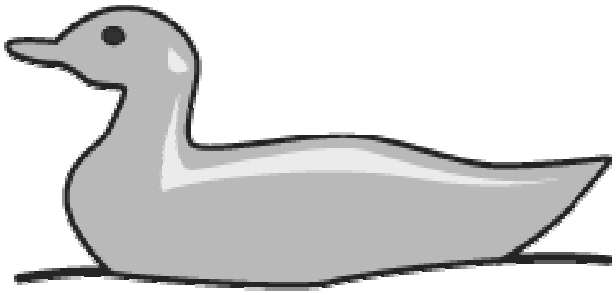

_____ paper clips long

_____ inches long

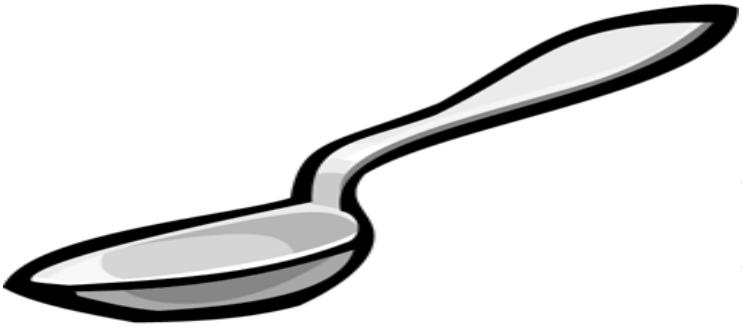

_____ paper clips long

_____ inches long

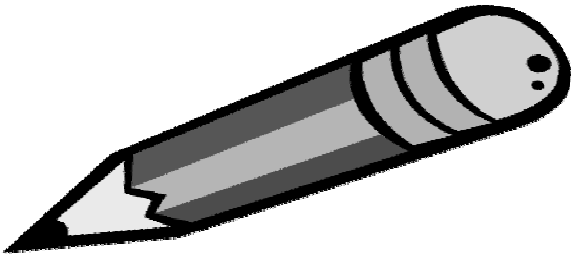

_____ paper clips long

_____ inches long

©2005abcteach.com

Answer Sheet: "How Long Are These Lengths?" (worksheet #1)
(Answers for "paper clips" will vary according to the size of paperclip that was used.)

Alligator: 5 inches

Fish: 6 inches

Car: 3 inches

Comb: 3 inches

Duck: 3 inches

Spoon: 4 inches

Pencil: 3 inches

©2005abcteach.com