Math Worksheet: Sub Math

Count the number of shapes in each group, take the second group away from the first, and write how many shapes remain.

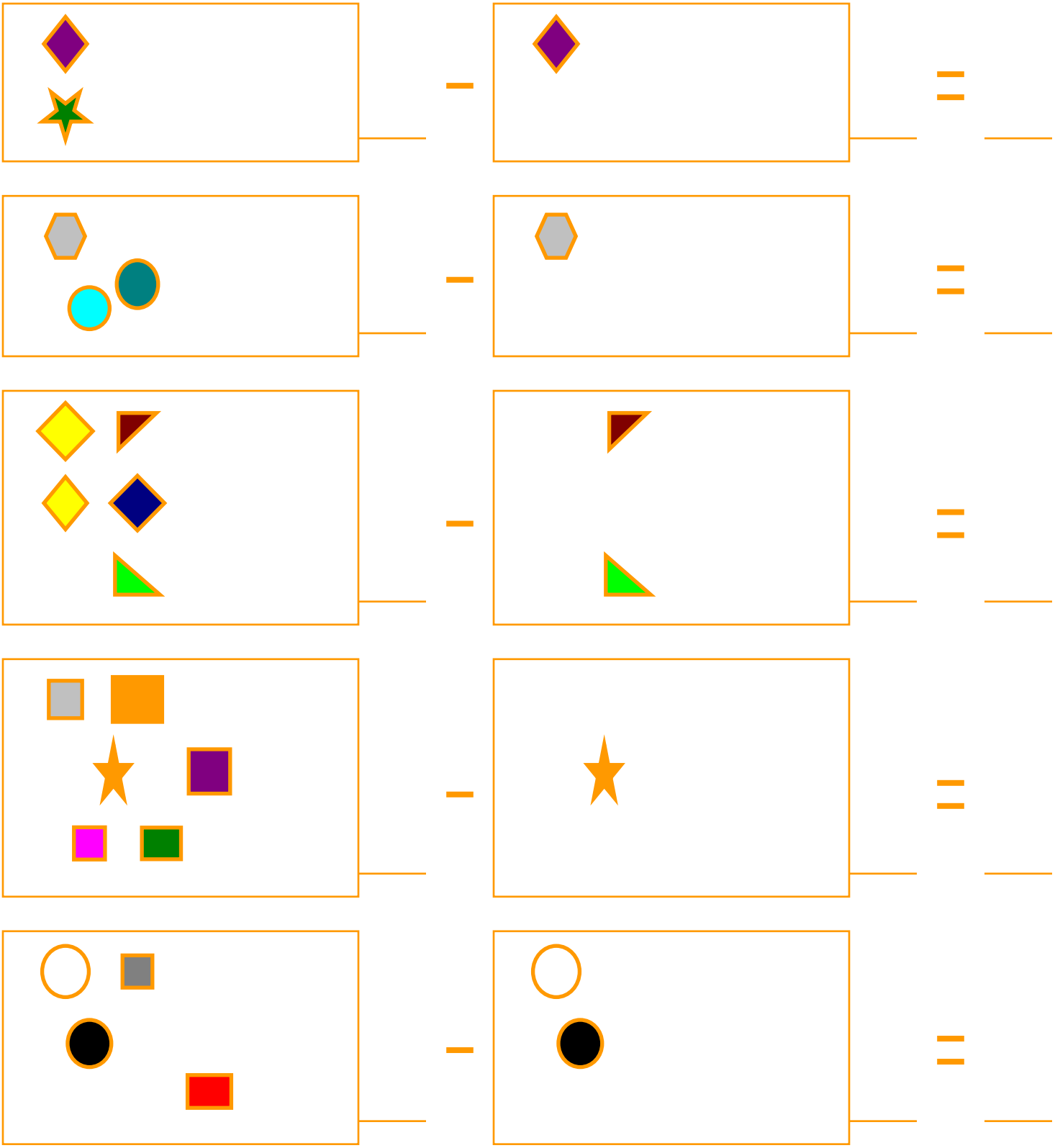

Copyright 2001-2005 abcteach - All Rights Reserved

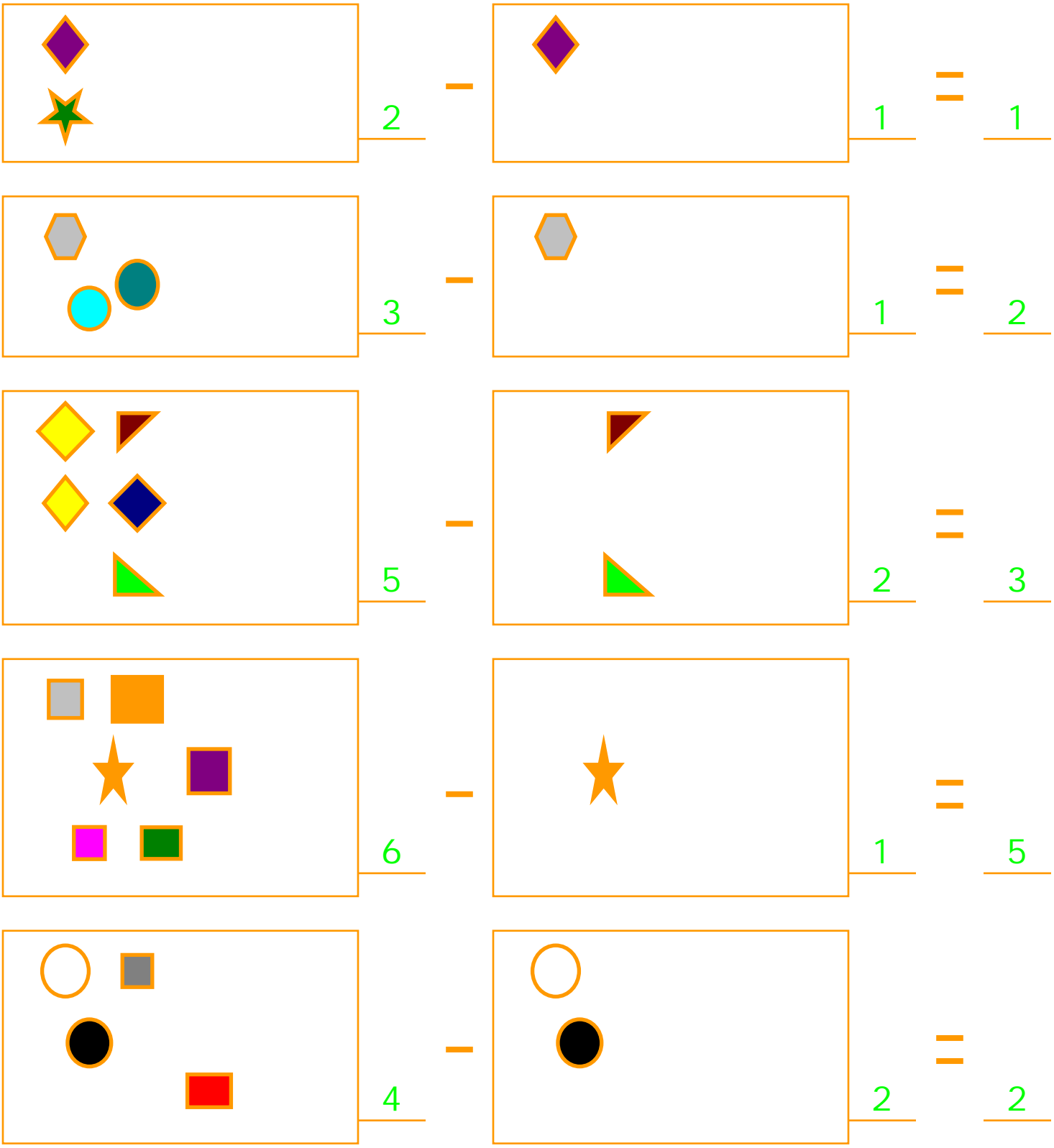

Copyright 2001-2005 abcteach - All Rights Reserved