Name:

Morning MATH

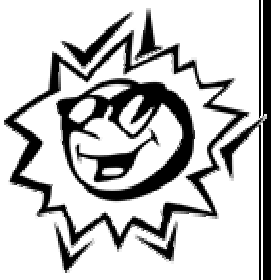

Complete the following math problems:

1. Which number is in the TENS PLACE?

27 _____

42 _____

364 _____

2. Which number is in the HUNDREDS PLACE?

456 _____

1,321 _____

509 _____

3. Write a number that has 7 in the HUNDREDS PLACE:

_____

©2005abcteach.com

Name:

Morning MATH

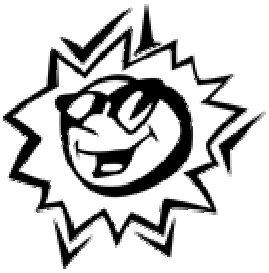

Complete the following math problems:

1. Which number is in the TENS PLACE?

27 _____

42 _____

364 _____

2. Which number is in the HUNDREDS PLACE?

456 _____

1,321 _____

509 _____

3. Write a number that has 7 in the HUNDREDS PLACE:

_____

©2005abcteach.com

Name: **Answer Key**

Morning MATH

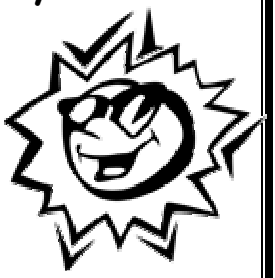

Complete the following math problems:

1. Which number is in the TENS PLACE?

27	2
42	4
364	6

2. Which number is in the HUNDREDS PLACE?

456	4
1,321	3
509	5

3. Write a number that has 7 in the HUNDREDS PLACE:

Answers will vary

©2005abcteach.com

©2005abcteach.com