Name_____**Date**_____

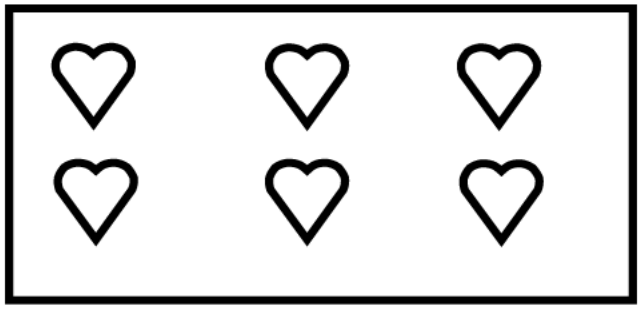

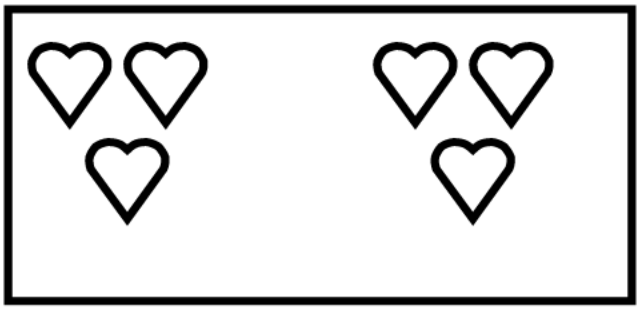

$3 \times 2 = \square$

(3 sets of 2)

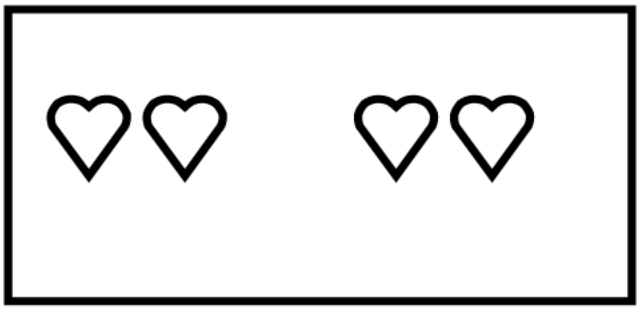

$2 \times 3 = \square$

(2 sets of 3)

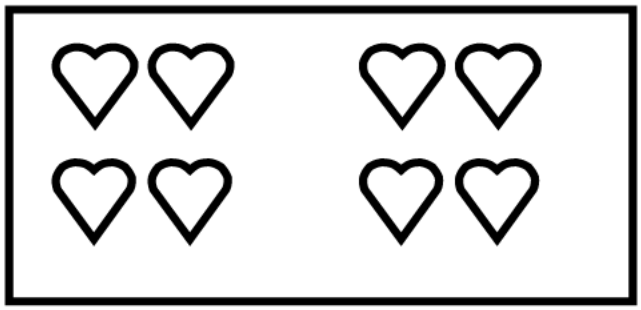

$2 \times 2 = \square$

(2 sets of 2)

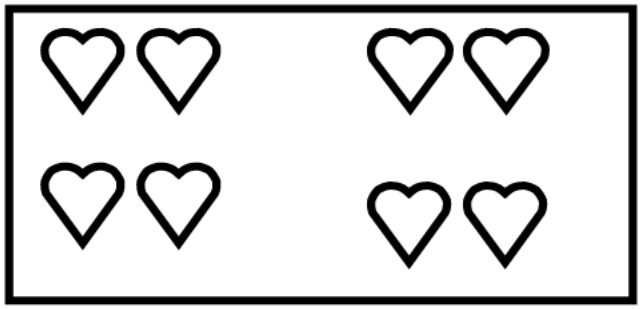

$2 \times 4 = \square$

(2 sets of 4)

$4 \times 2 = \square$

(4 sets of 2)

copyright 2005 abcteach.com