Let's Subtract!

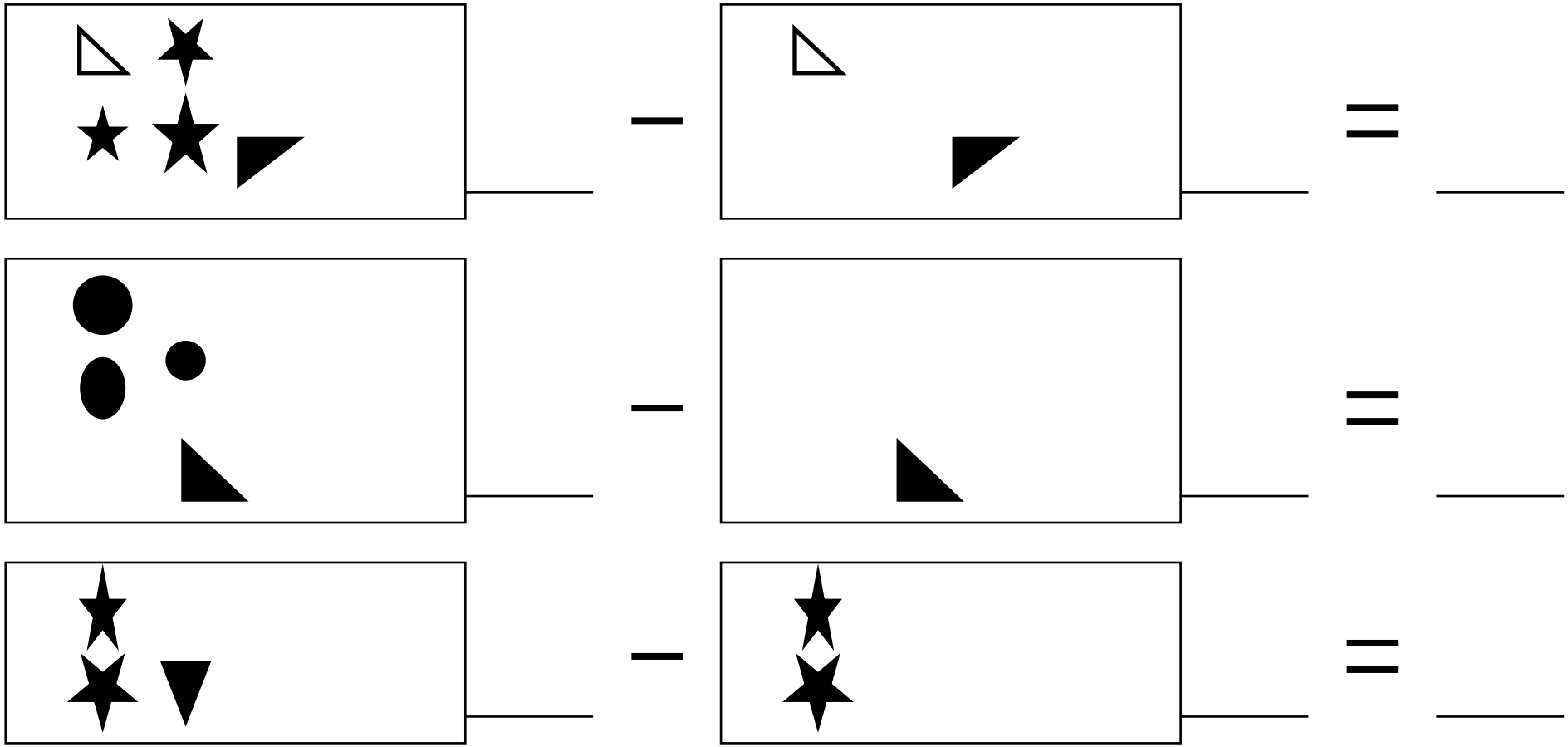

Count the number of shapes in each group, take the second group away from the first, and write how many shapes remain.

©2001-2006 abcteach® - All Rights Reserved

User-created with abctools™... www.abcteach.com

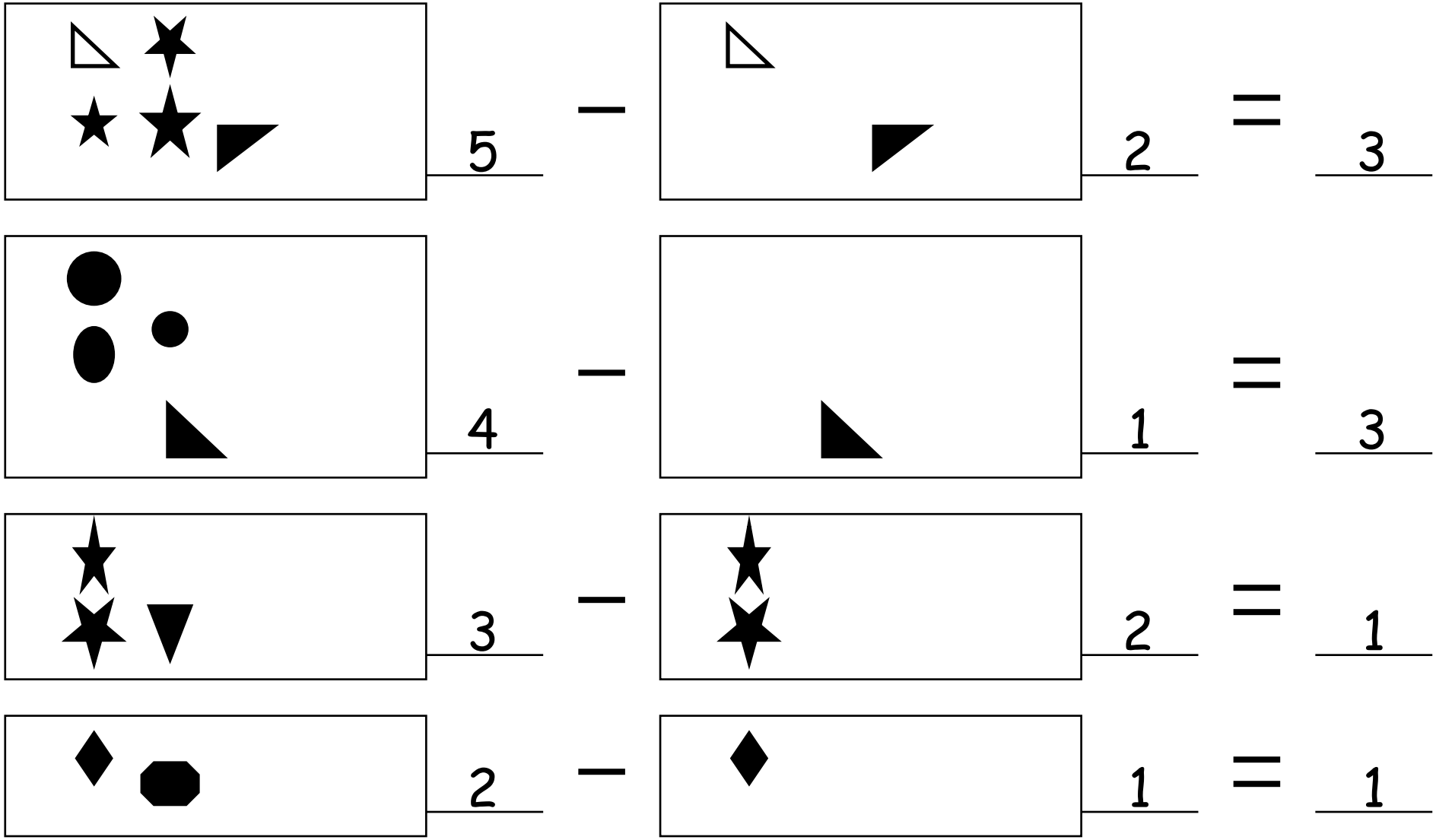

©2001-2006 abcteach® - All Rights Reserved

User-created with abctools™... www.abcteach.com