Name_____**Date**_____

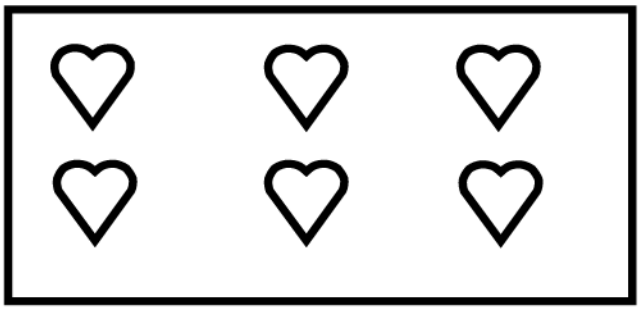

3 2 = ☐

(3 sets of 2)

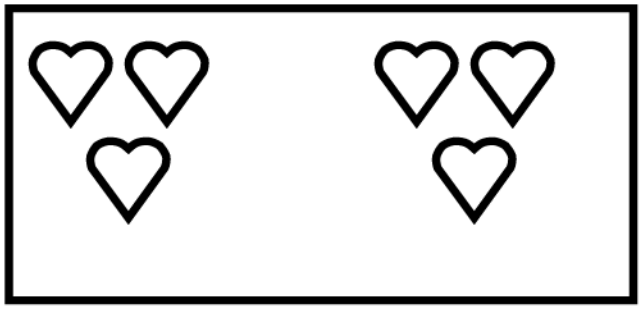

2 3 = ☐

(2 sets of 3)

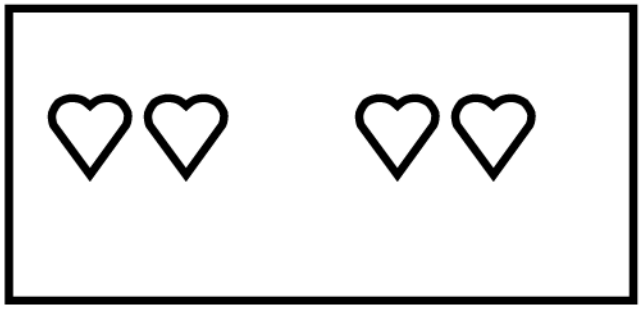

2 2 = ☐

(2 sets of 2)

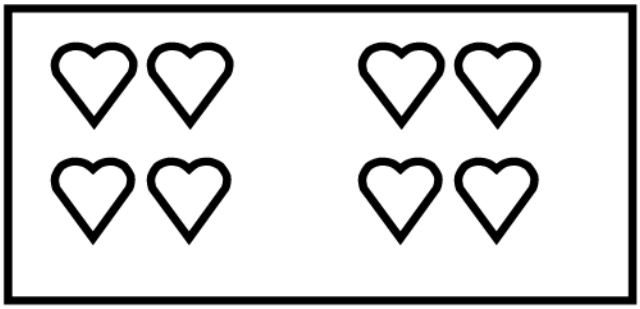

2 4 = ☐

(2 sets of 4)

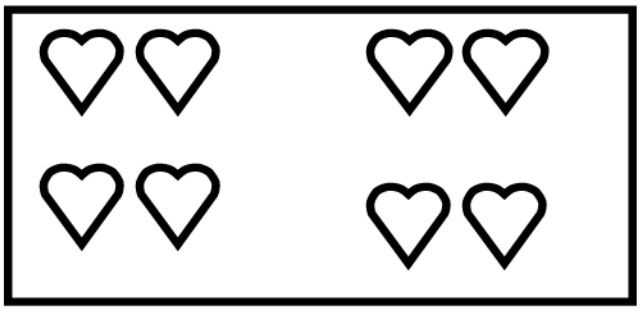

4 2 = ☐

(4 sets of 2)

copyright 2005 abcteach.com