Name: _____ Date: _____

Read SI Metric Ruler

Write the distance between the arrows in centimeters.

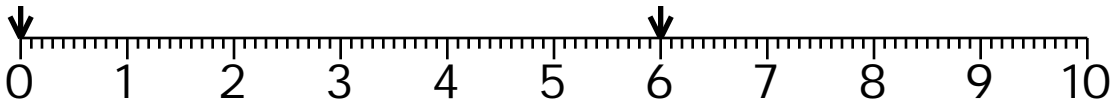

_____

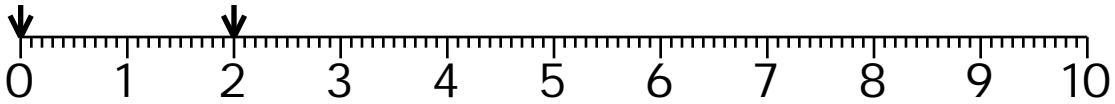

_____

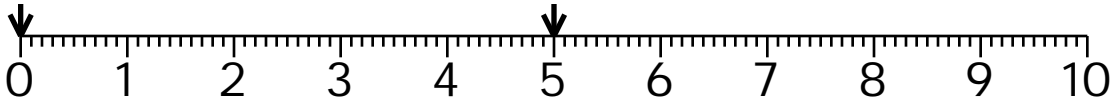

_____

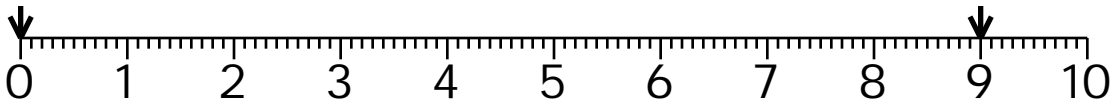

_____

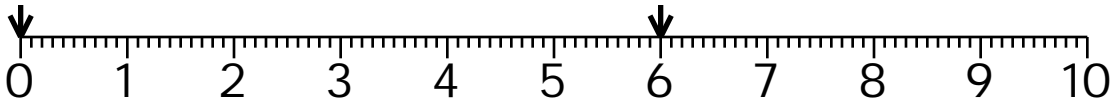

_____

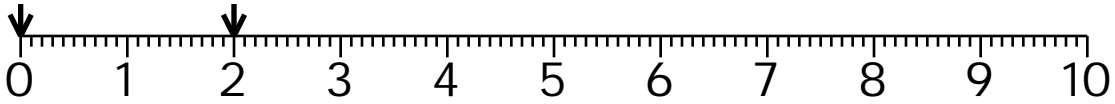

_____

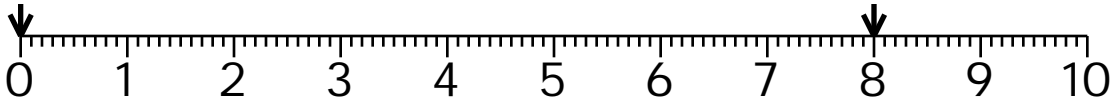

_____

Copyright 2001-2006 abcteach - All Rights Reserved

Answers for Read SI Metric Ruler

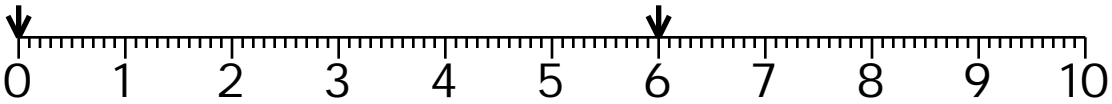

6 _____

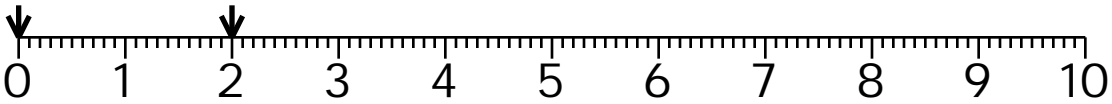

2 _____

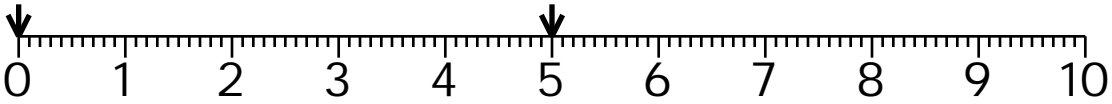

5 _____

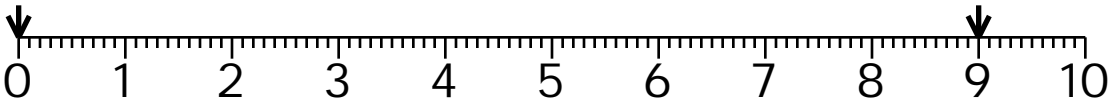

9 _____

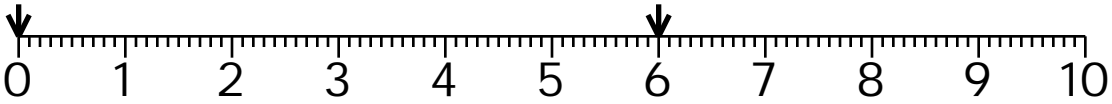

6 _____

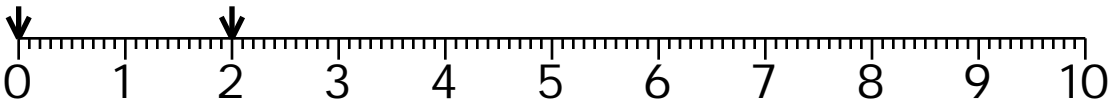

2 _____

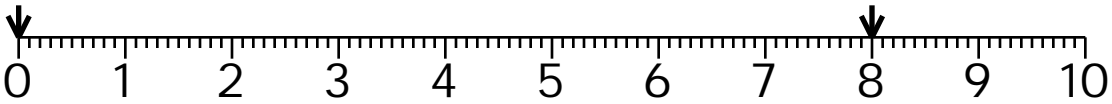

8 _____

Copyright 2001-2006 abcteach - All Rights Reserved